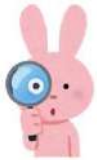

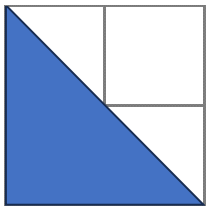

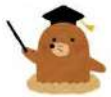

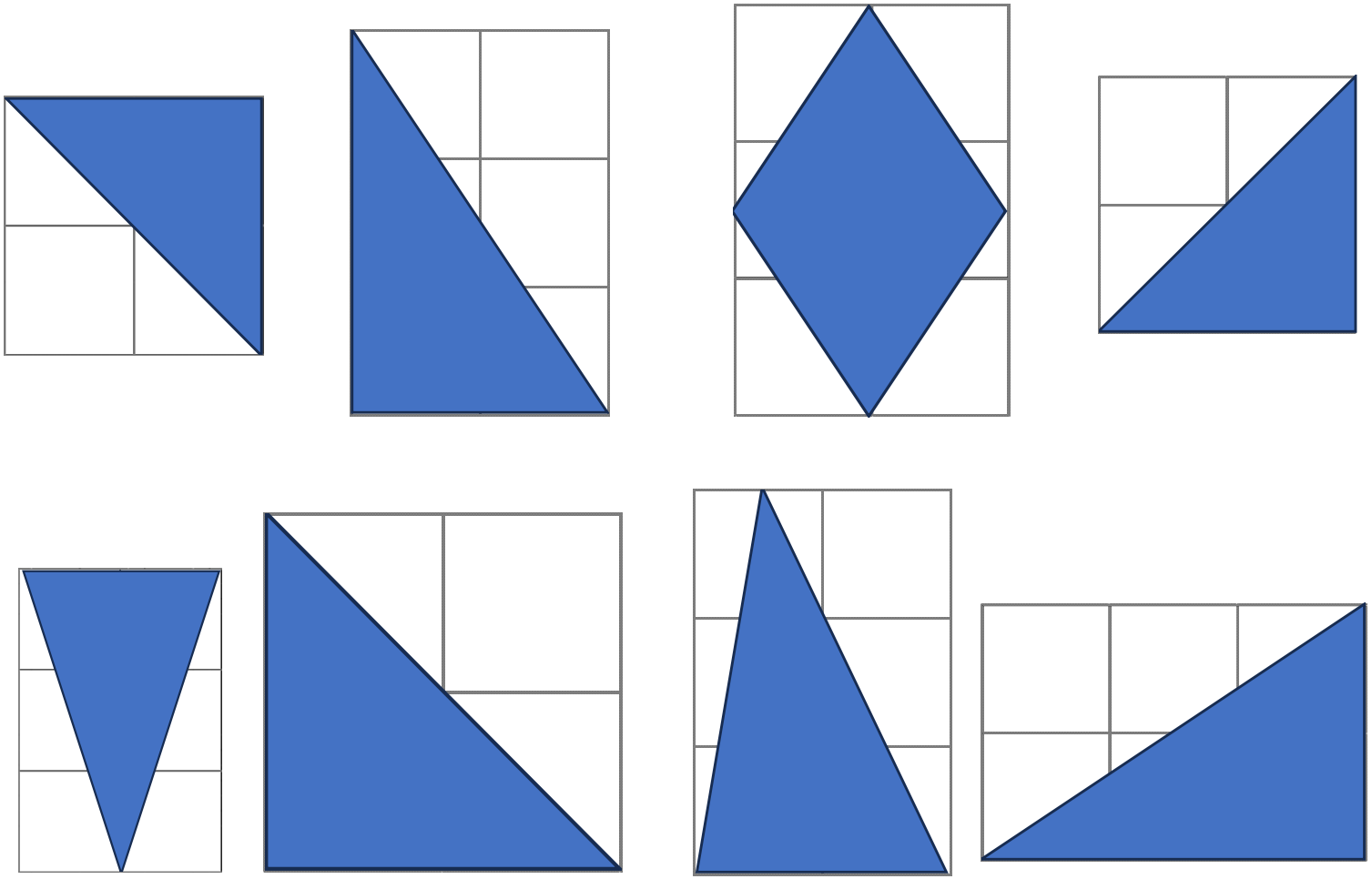

←のずと　おなじかたちはどれかな？ ◯ でかこもう。

←のずとおなじかたちは　なんこあるかな？

むきやおおきさは
ちがうこともあるよ！

おなじかたちは

こ

答えはこちら

図形探し①

100TEN KIDS
print free

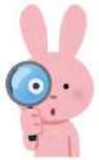

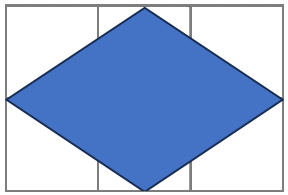

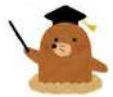

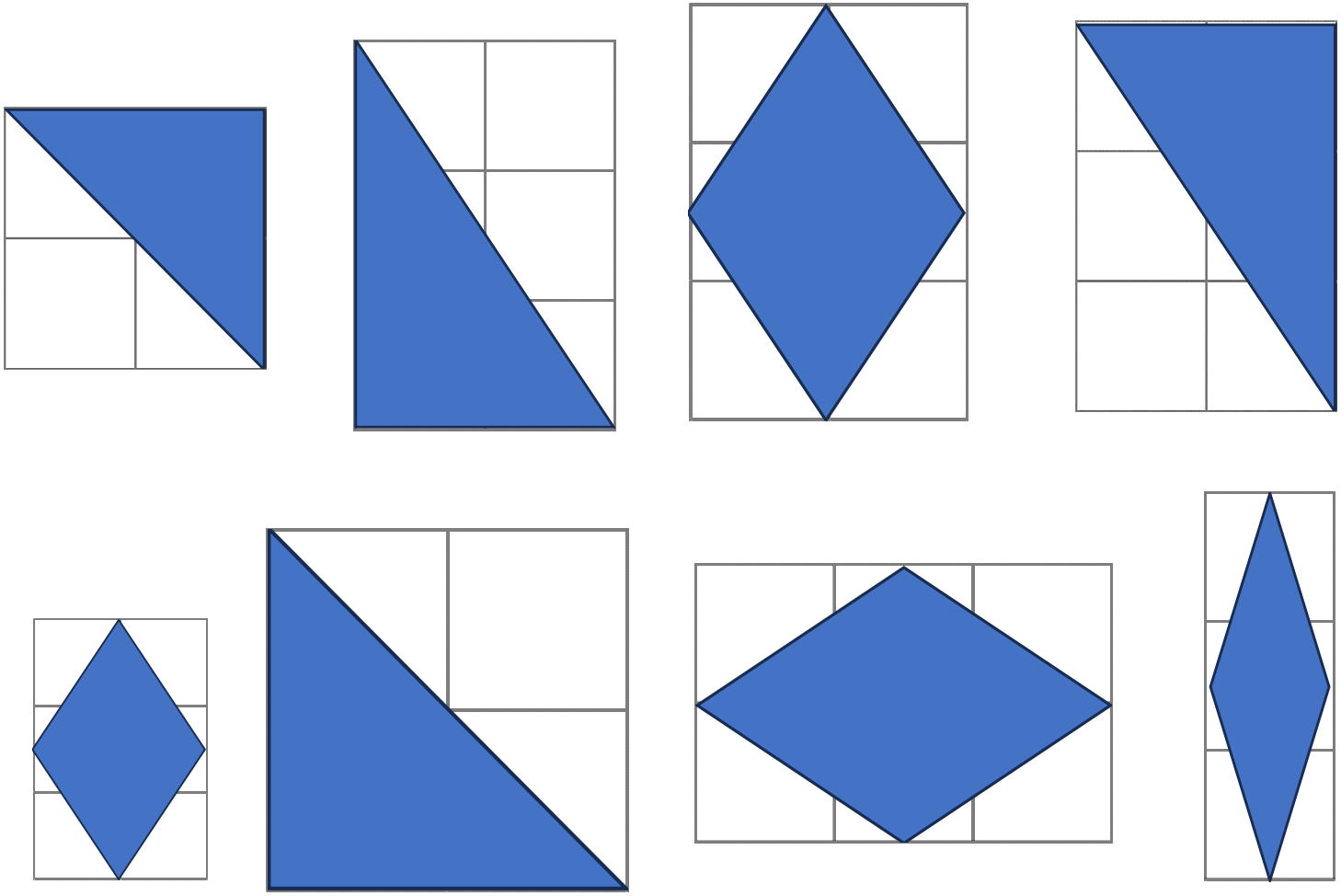

←のずと　おなじかたちはどれかな？ ◯ でかこもう。

←のずとおなじかたちは　なんこあるかな？

むきやおおきさは
ちがうこともあるよ！

おなじかたちは

こ

答えはこちら

図形探し③

100TEN KIDS

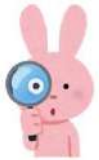

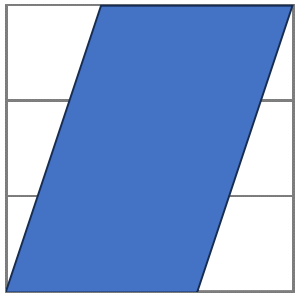

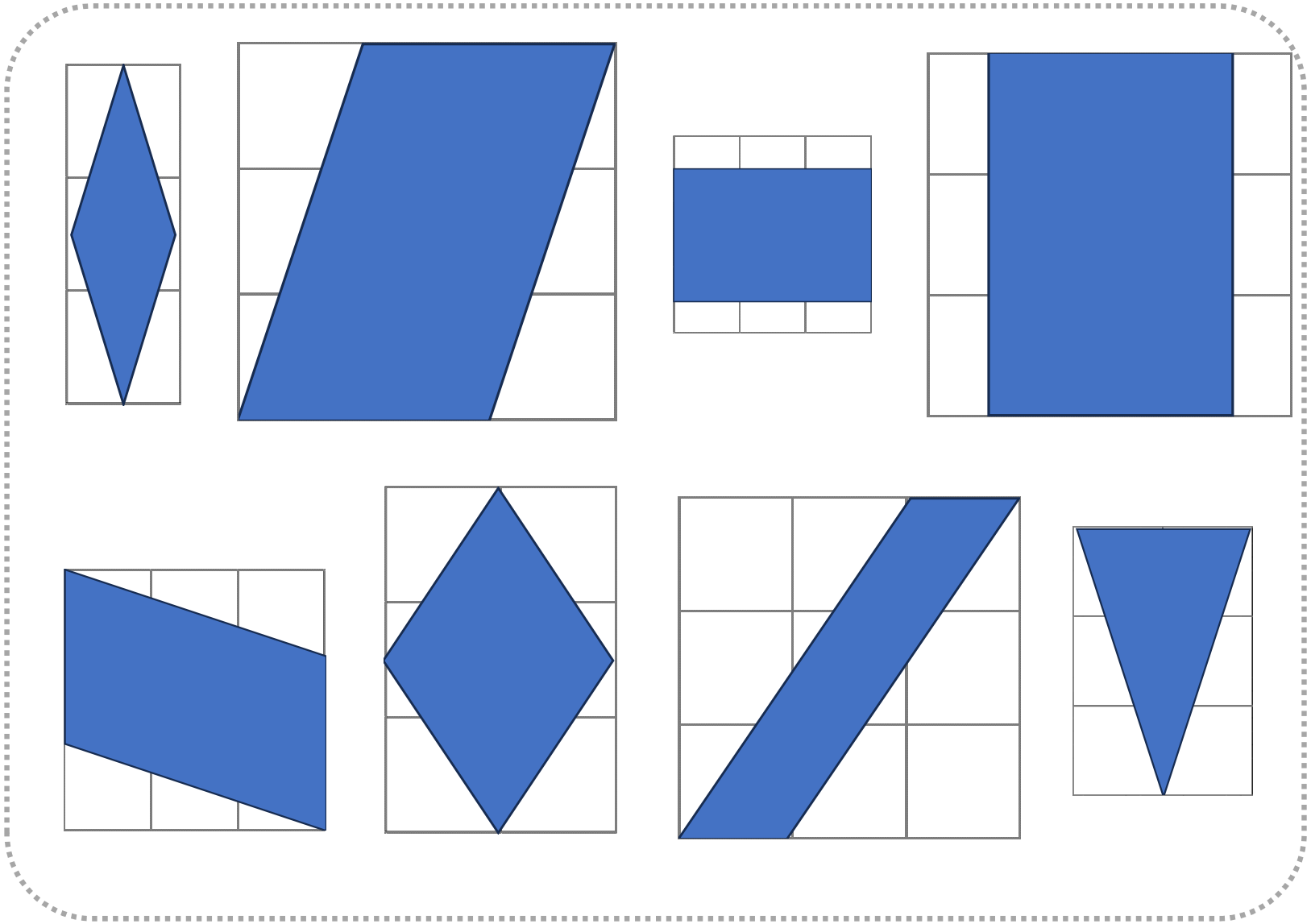

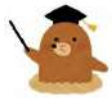

←のずと　おなじかたちはどれかな？ ◯ でかこもう。

←のずとおなじかたちは　なんこあるかな？

むきやおおきさは
ちがうこともあるよ！

おなじかたちは

こ

答えはこちら

図形探し③

100TEN KIDS

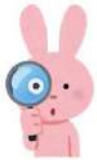

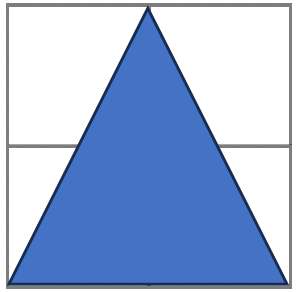

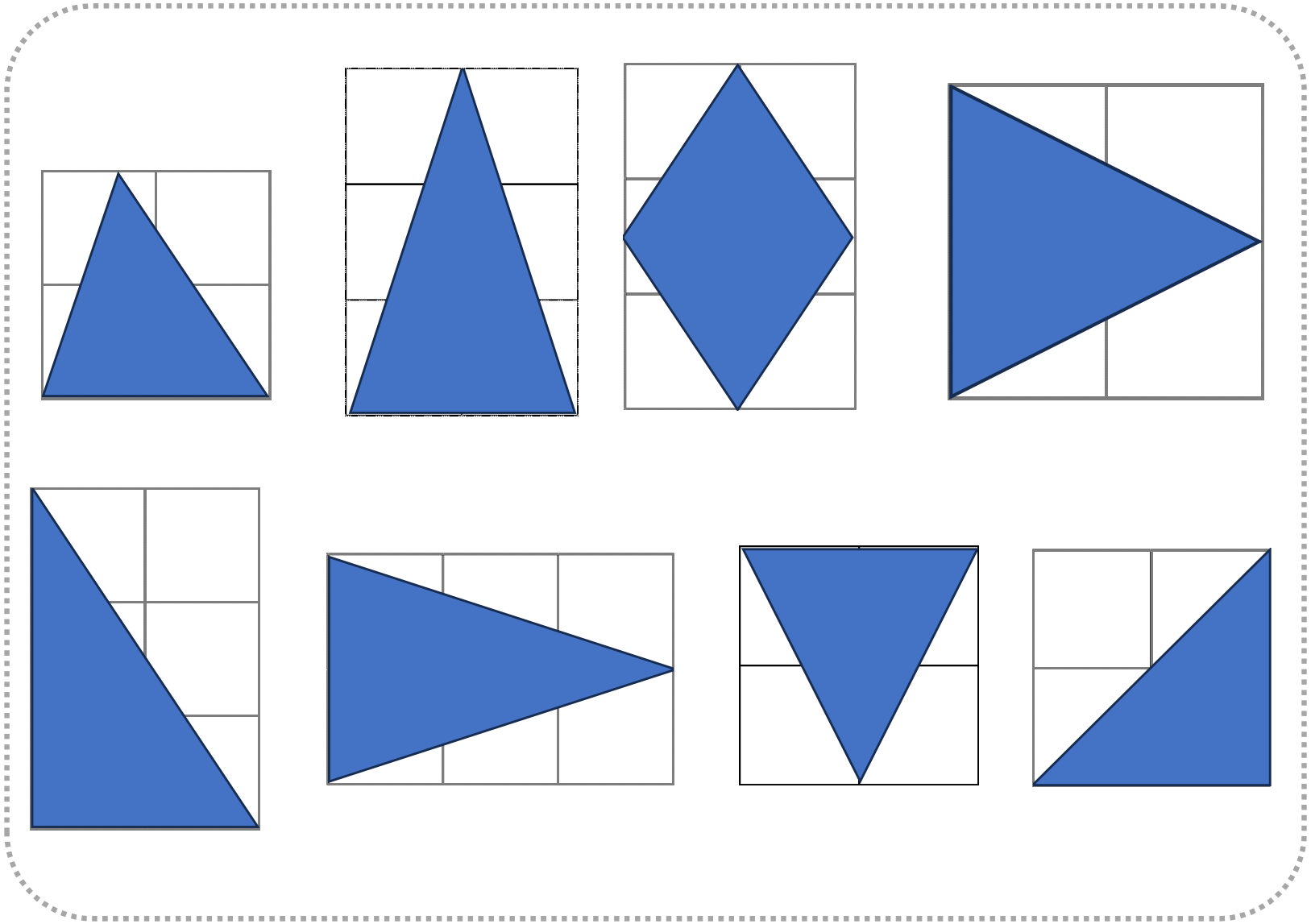

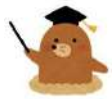

←のずと　おなじかたちはどれかな？ ◯ でかこもう。

←のずとおなじかたちは　なんこあるかな？

むきやおおきさは
ちがうこともあるよ！

おなじかたちは

こ

答えはこちら

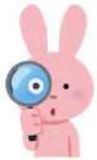

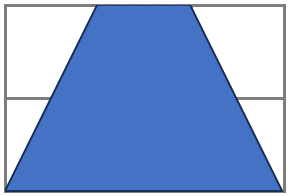

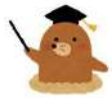

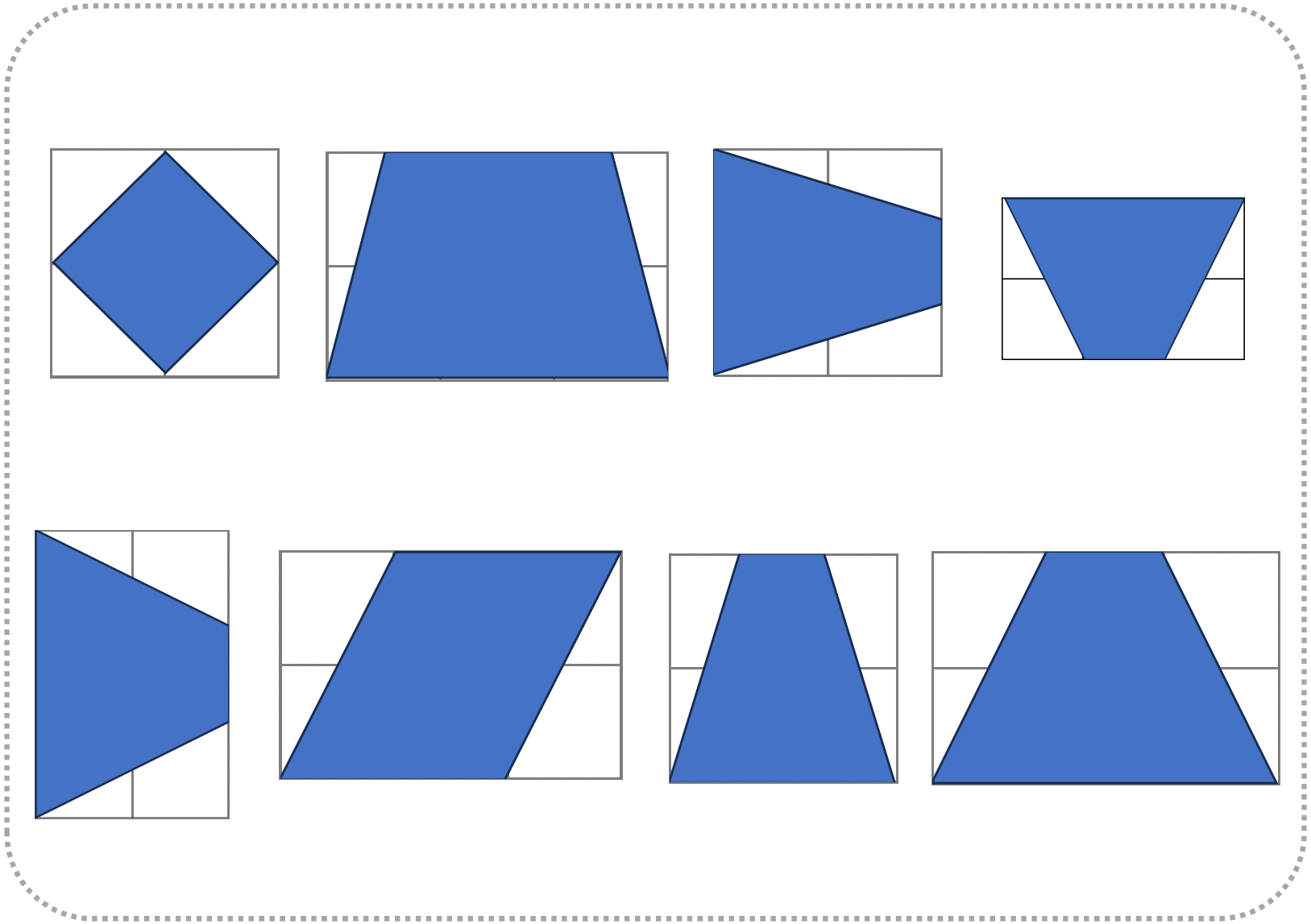

図形探し④

100TEN KIDS

←のずと　おなじかたちはどれかな？ ◯ でかこもう。

←のずとおなじかたちは　なんこあるかな？

むきやおおきさは
ちがうこともあるよ！

おなじかたちは

こ

答えはこちら

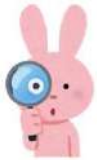

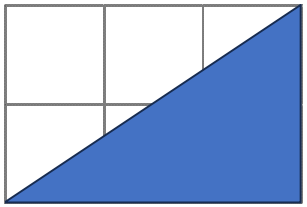

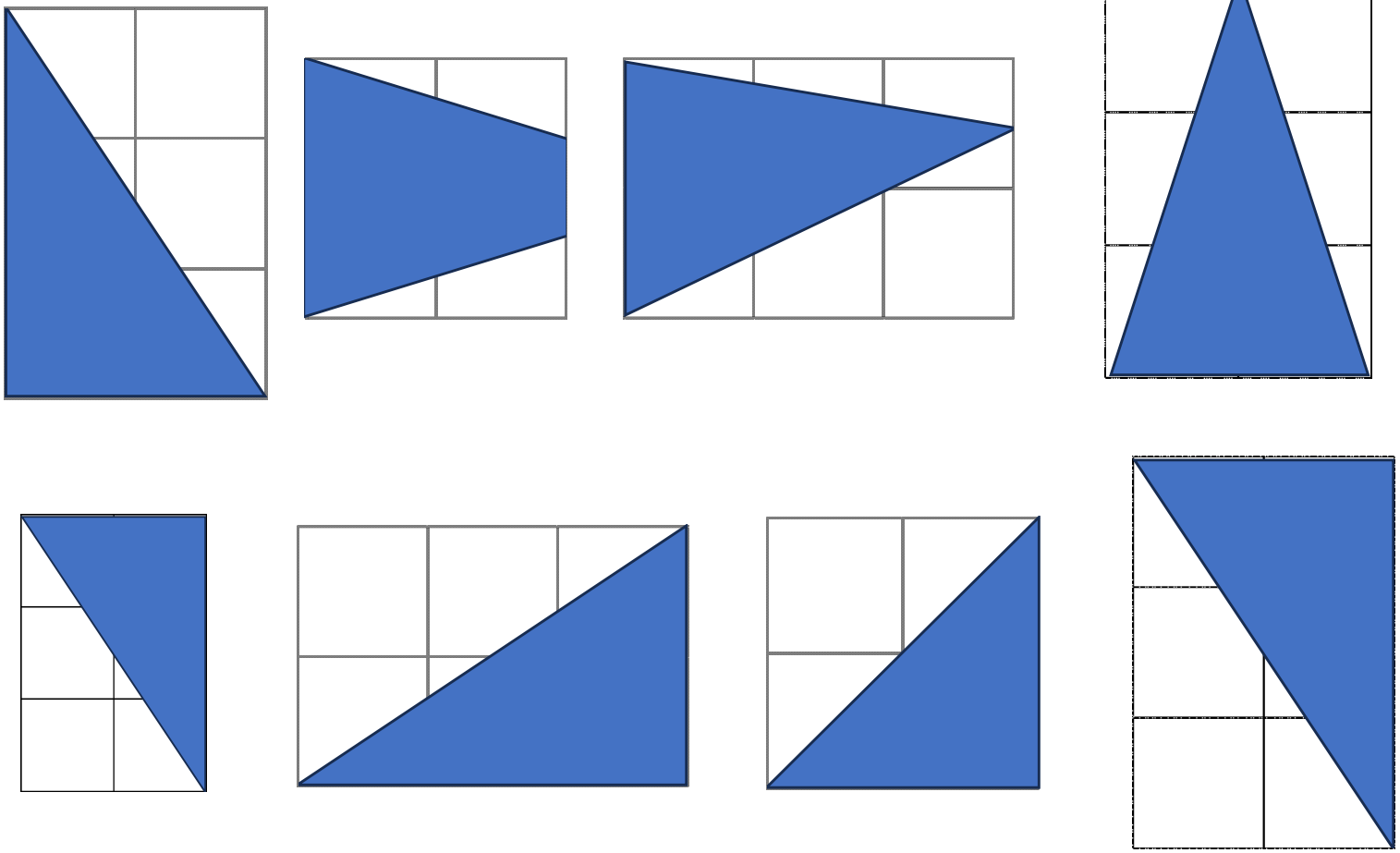

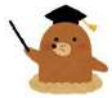

図形探し⑤

100TEN KIDS

←のずと　おなじかたちはどれかな？ ◯ でかこもう。

←のずとおなじかたちは　なんこあるかな？

むきやおおきさは
ちがうこともあるよ！

おなじかたちは

こ

答えをみる

図形探し⑥

100TEN KIDS

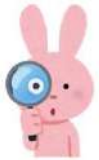

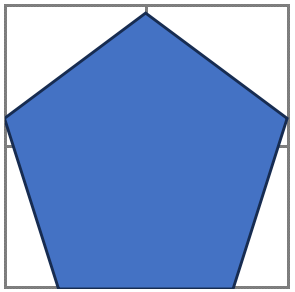

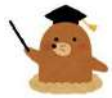

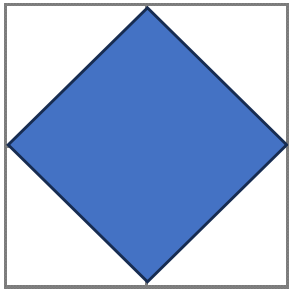

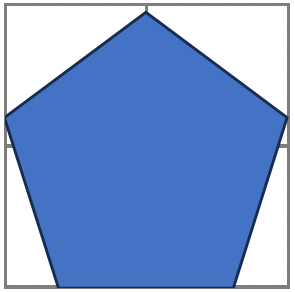

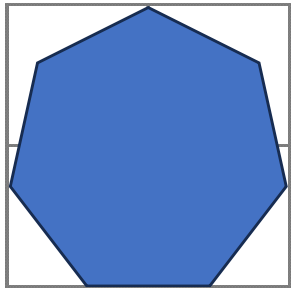

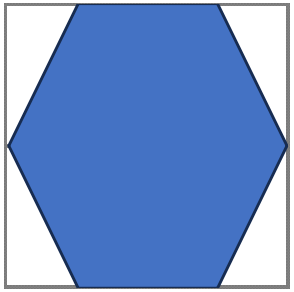

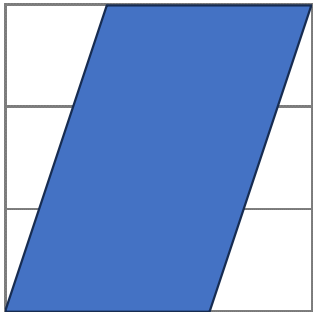

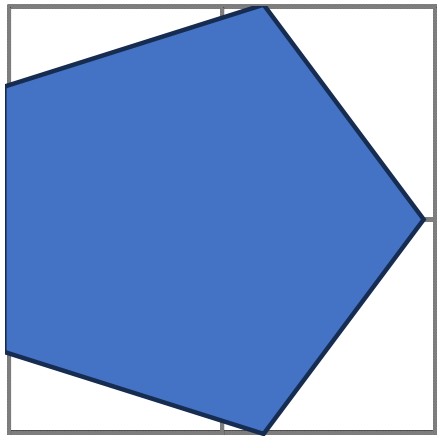

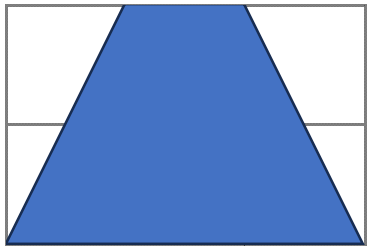

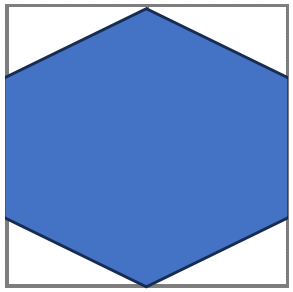

←のずと　おなじかたちはどれかな？ ◯ でかこもう。

←のずとおなじかたちは　なんこあるかな？

むきやおおきさは
ちがうこともあるよ！

おなじかたちは

こ

答えはこちら

図形探し⑦

100TEN KIDS

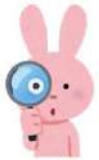

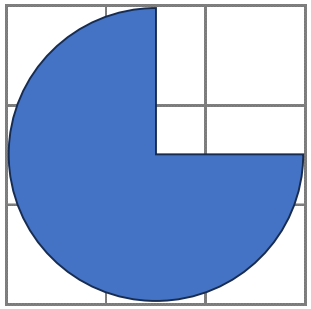

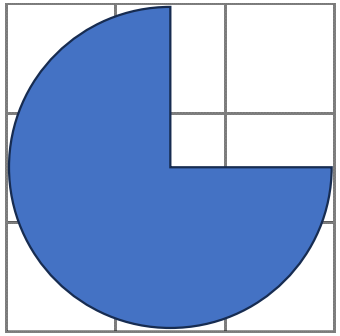

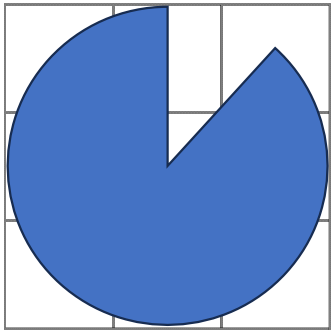

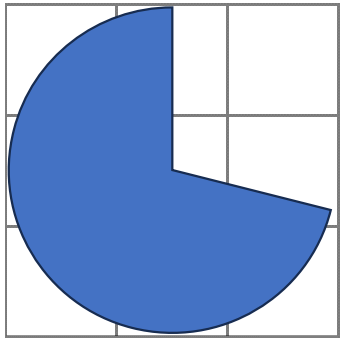

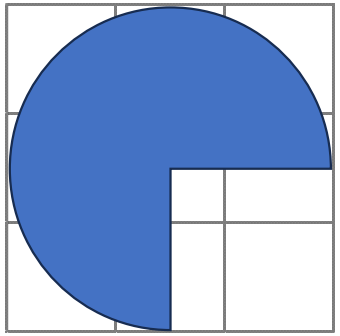

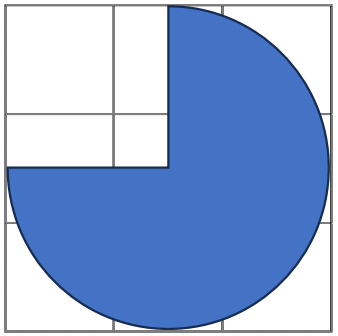

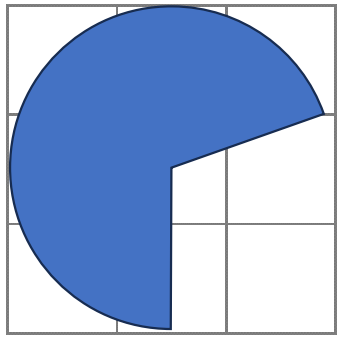

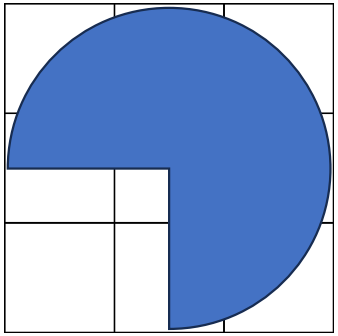

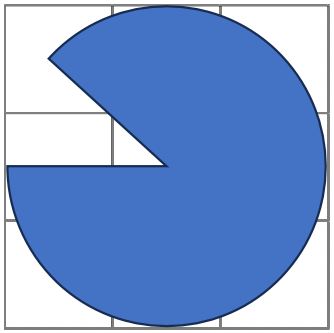

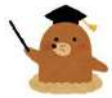

←のずと　おなじかたちはどれかな？ ◯ でかこもう。

←のずとおなじかたちは　なんこあるかな？

むきやおおきさは
ちがうこともあるよ！

おなじかたちは

こ

答えはこちら

図形探し⑧

100TEN KIDS
print free

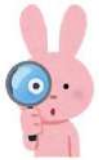

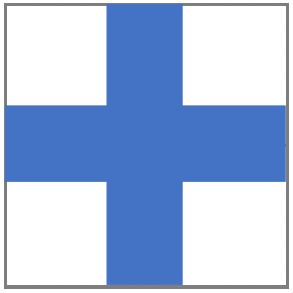

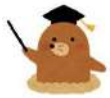

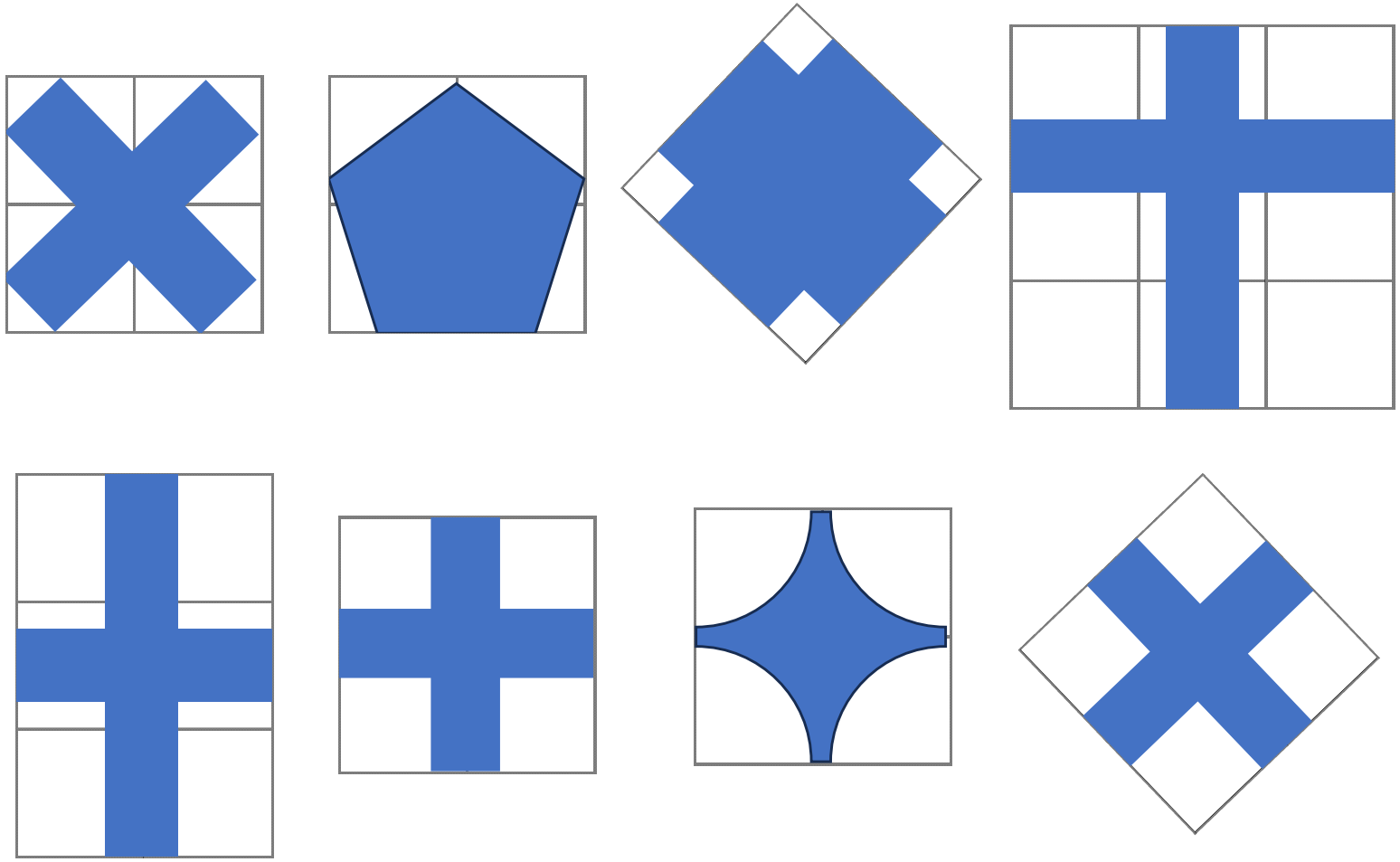

←のずと　おなじかたちはどれかな？ でかこもう。

←のずとおなじかたちは　なんこあるかな？

むきやおおきさは
ちがうこともあるよ！

おなじかたちは

こ

答えはこちら

図形探し⑨

100TEN KIDS

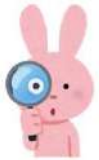

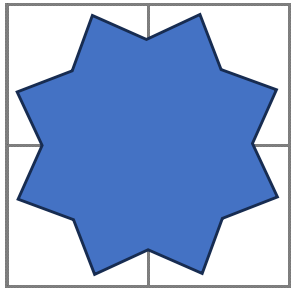

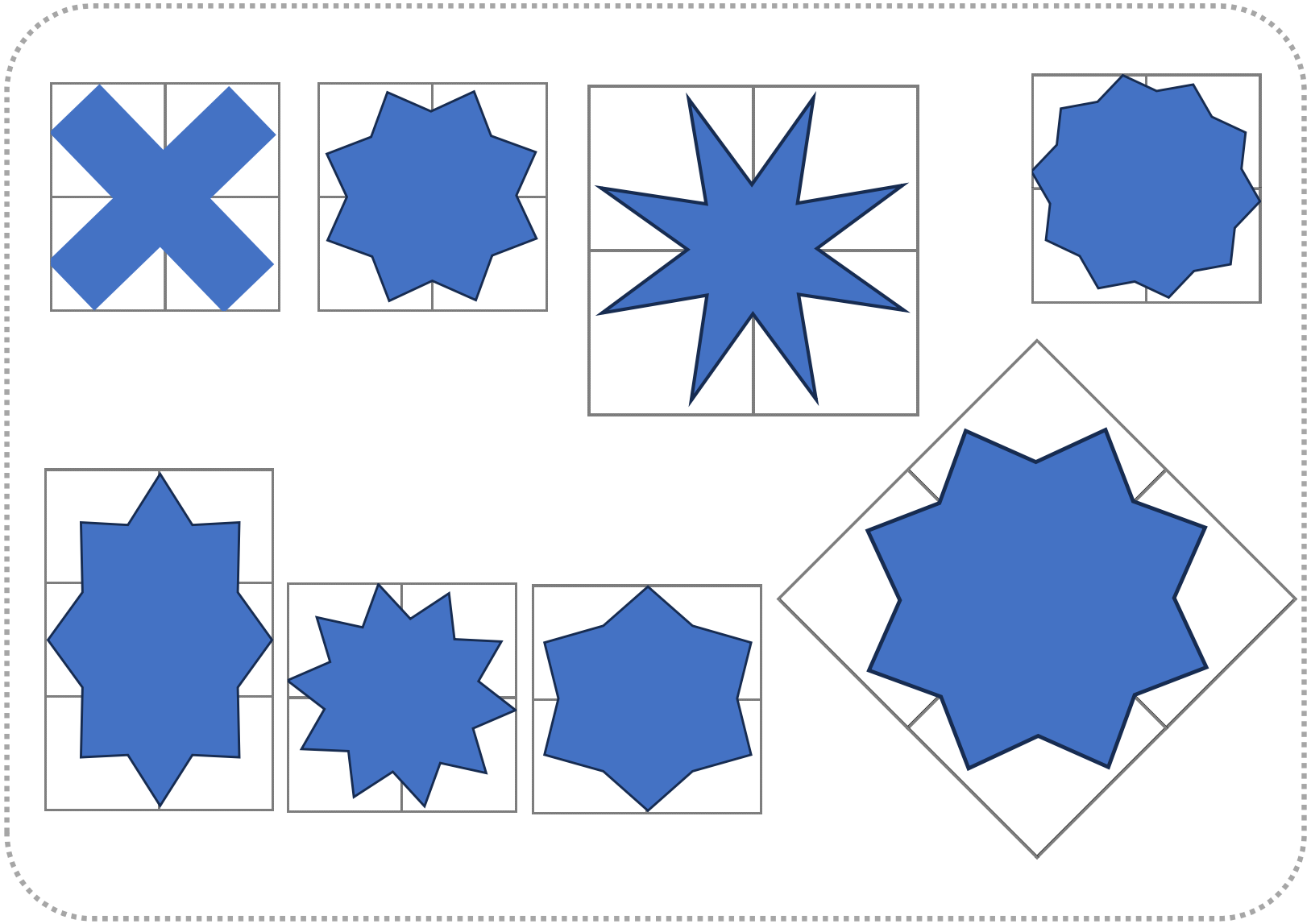

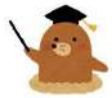

←のずと　おなじかたちはどれかな？ ◯ でかこもう。

←のずとおなじかたちは　なんこあるかな？

むきやおおきさは
ちがうこともあるよ！

おなじかたちは

こ

答えはこちら

図形探し⑩

100TEN KIDS